Numbered Eggs in the Easter Rings

Puzzle 1

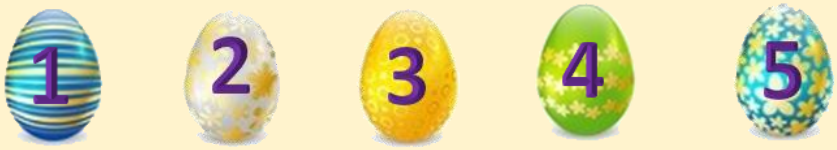

We had five numbered Easter eggs and put one in each space made by the Easter Rings.

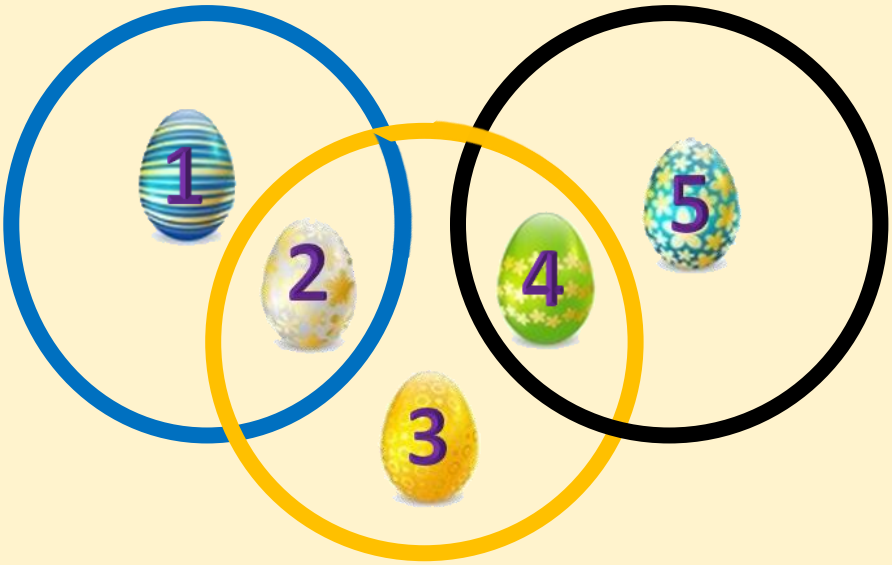

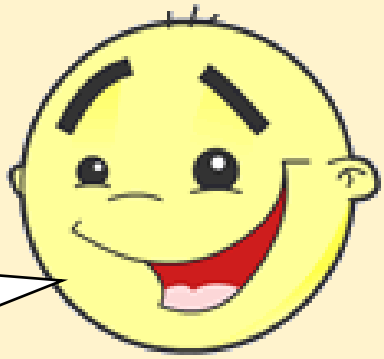

Can you make the numbers in each ring add to 6?
Is 6 the only total that this works for?

Numbered Eggs in the Easter Rings

Puzzle 2

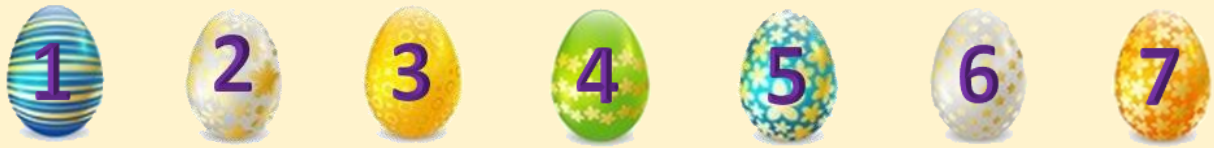

We had seven numbered Easter eggs and put one in each space made by the Easter Rings

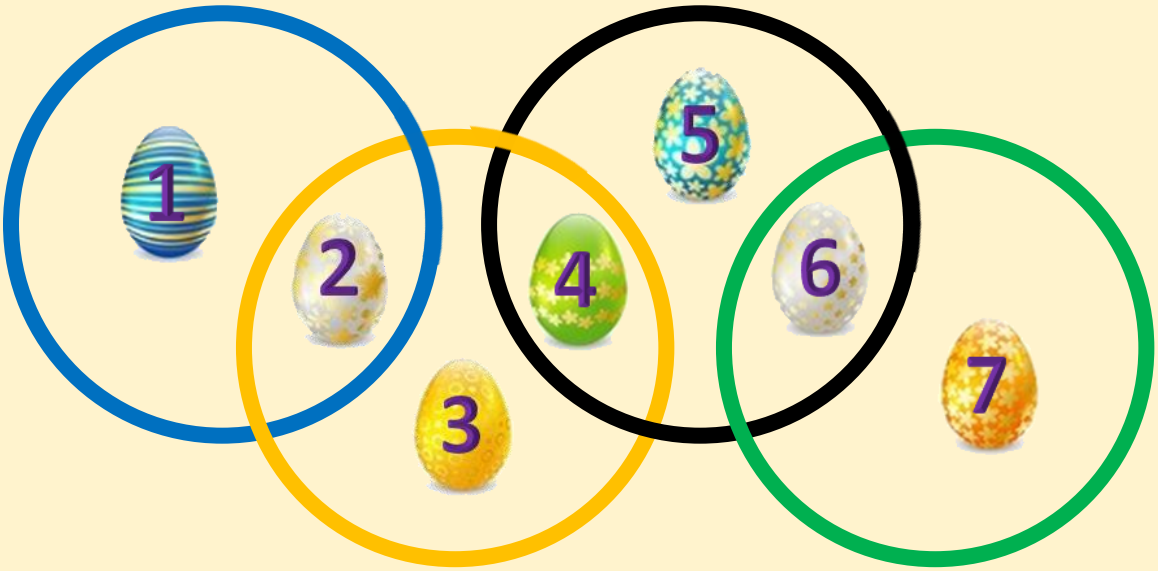

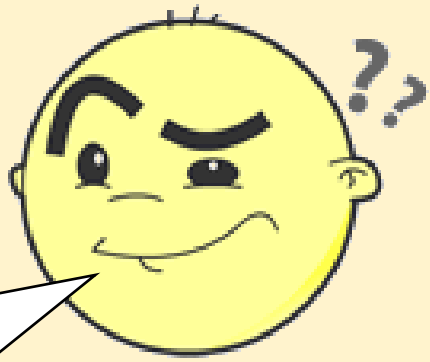

Can you make the numbers in each ring add to 10?
Is 10 the only total that this works for?

Numbered Eggs in the Easter Rings

Puzzle 3

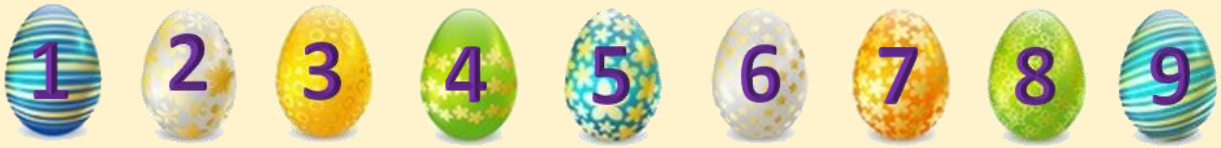

We had nine numbered Easter eggs and put one in each space made by the Easter Rings.

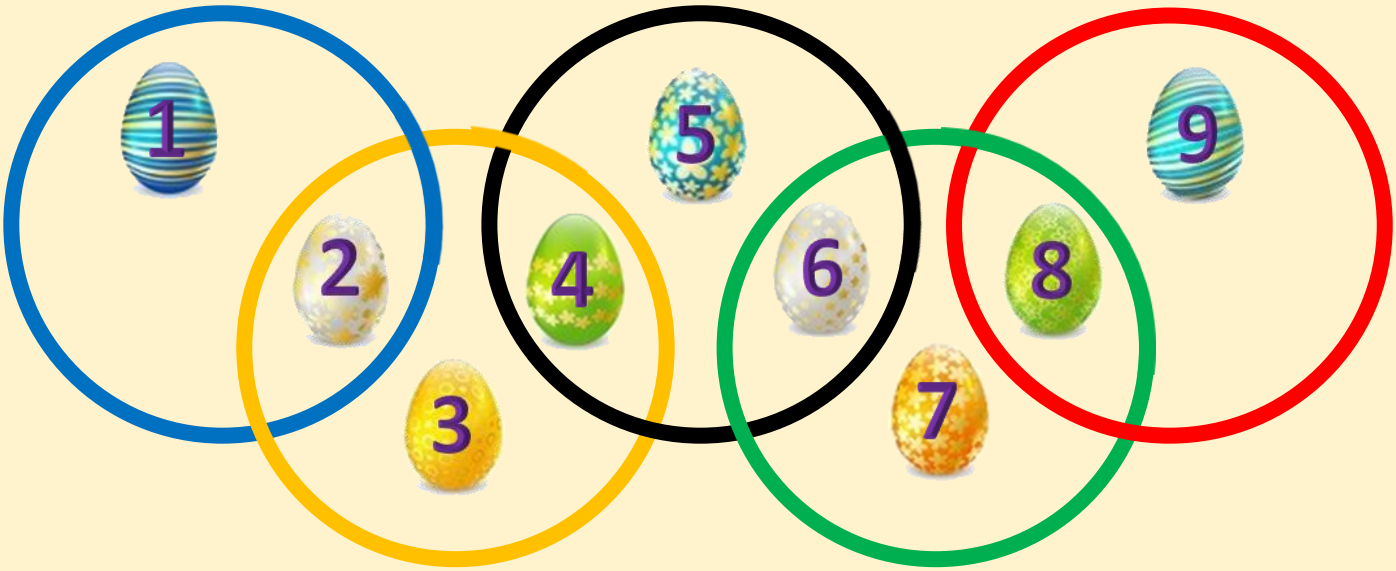

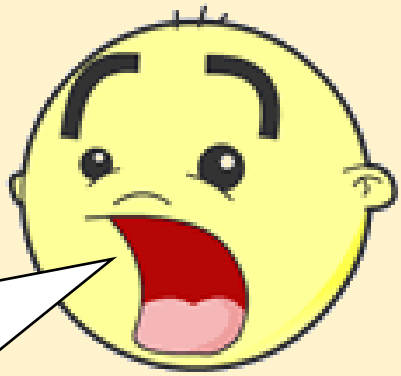

Can you make the numbers in each ring add to 11?
Is 11 the only total that this works for?